Downloadversion
Nur zum eigenen Gebrauch!

2. Übungen zum Einstieg

Übung 1: Bestimme jeweils den Bruchteil, der schwarz gekennzeichnet ist!

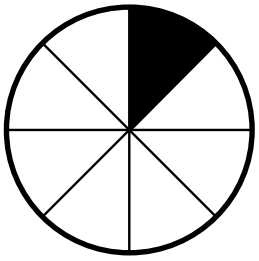

Bruchteil

_

Bruchteil

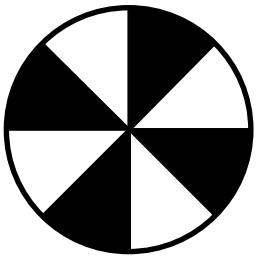

_

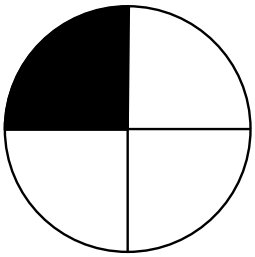

_

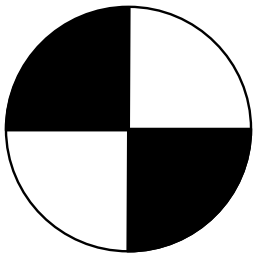

_

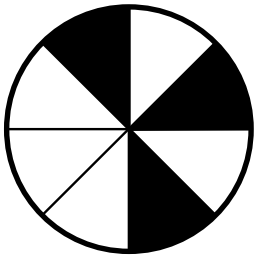

_

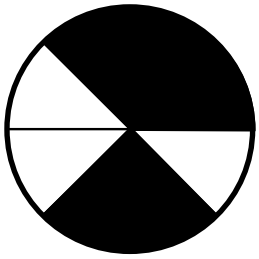

_

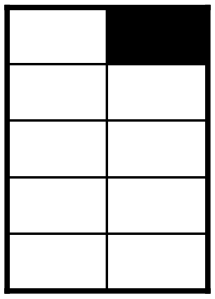

_

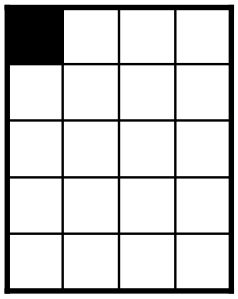

_

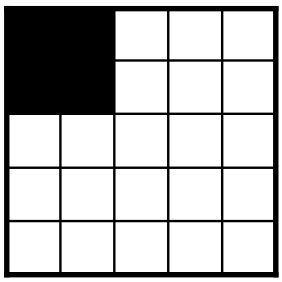

_

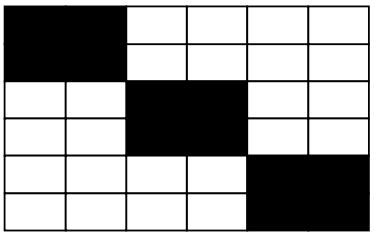

_